**Tutor-USA.com Worksheet**
**Geometry**
**Proving Lines Parallel**

**Name:** _____
**Date:** _____

**Find the value of x that makes** $a \parallel b$.

1)

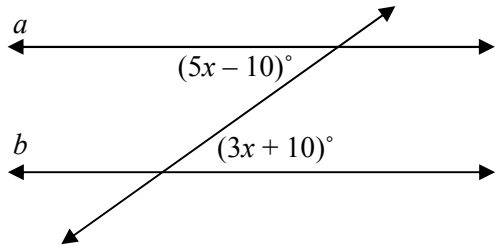


2)

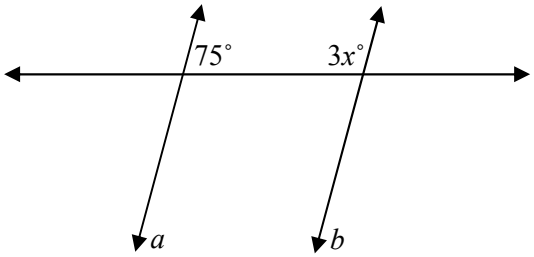


3)

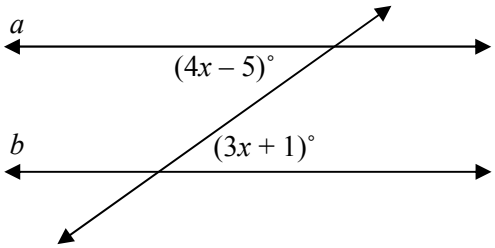


4)

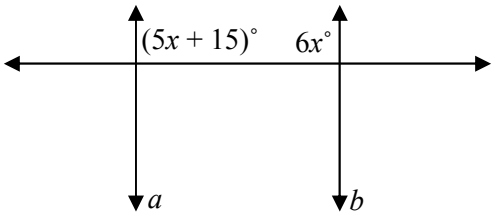


5)

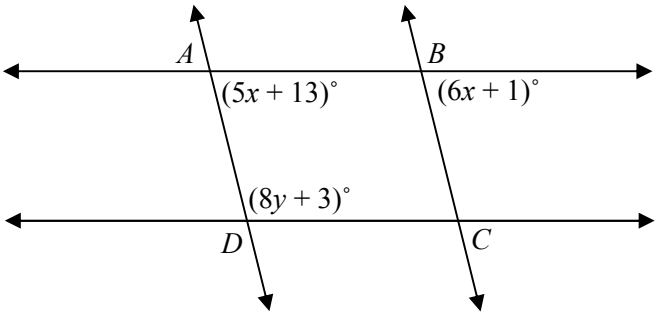

Find the values of $x$ and $y$ that makes $\overleftrightarrow{AB} \parallel \overleftrightarrow{CD}$ and $\overleftrightarrow{AD} \parallel \overleftrightarrow{BC}$.

.


©Tutor-USA.com All Rights Reserved

**Complete a two-column proof.**

6)

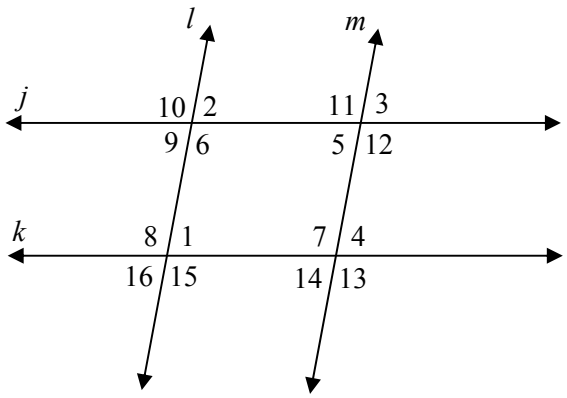

Given: $j \parallel k$; $\angle 1 \cong \angle 3$
Prove: $l \parallel m$

7)

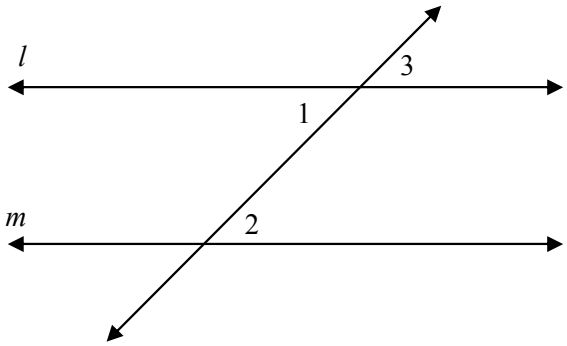

Given: $\angle 1 \cong \angle 2$
Prove: $l \parallel m$

 ©Tutor-USA.com All Rights Reserved 

*Answer Key*

1) 10
2) 35
3) 6
4) 15
5) x = 12, y = 13

6)
$j \parallel k$; $\angle 1 \cong \angle 3$ ..... given
$\angle 2 \cong \angle 1$ ..... If 2 lines are cut by transversal, then corr. angles are congruent
$\angle 2 \cong \angle 3$ ..... Transitive Property
Prove: $l \parallel m$ ..... If 2 lines are cut by a transversal and corr. angles are =, then lines are parallel

7)
$\angle 1 \cong \angle 2$ ..... given
$\angle 1 \cong \angle 3$ ..... vertical angles are congruent
$\angle 2 \cong \angle 3$ ..... transitive property of congruence
$l \parallel m$ ..... if corresponding angles are congruent, then lines are parallel

 ©Tutor-USA.com All Rights Reserved 